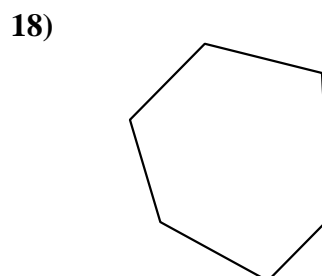
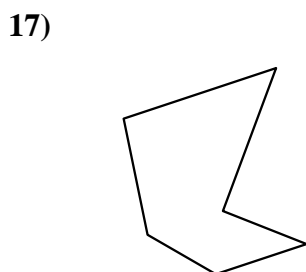

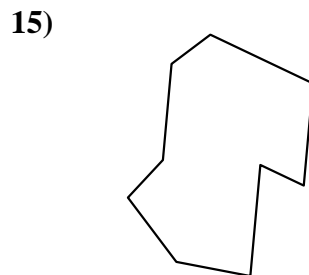
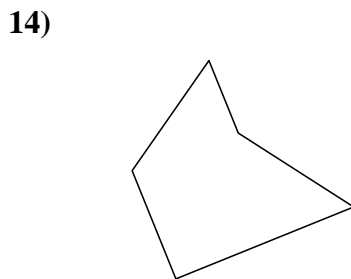
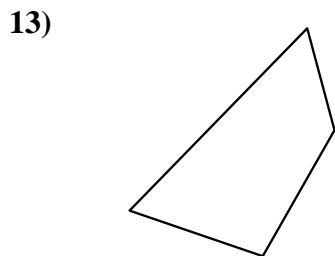
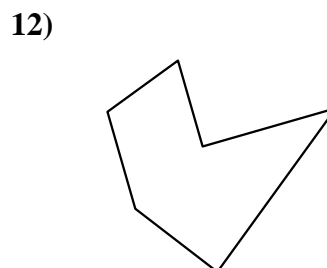
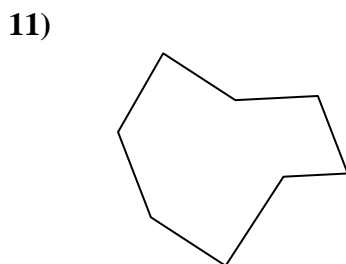
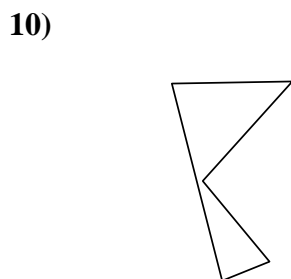

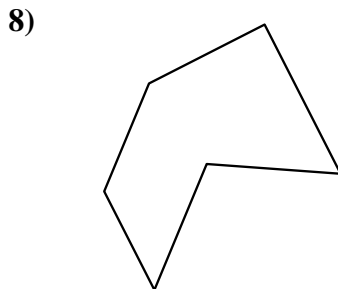
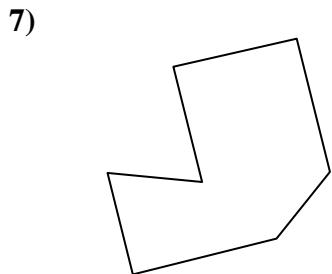
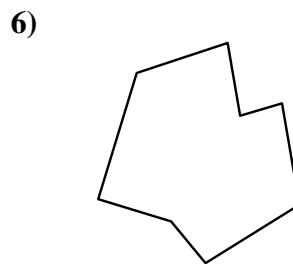


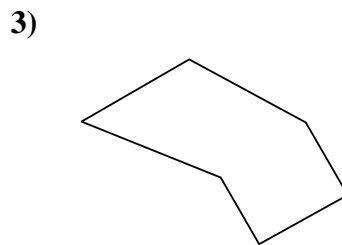

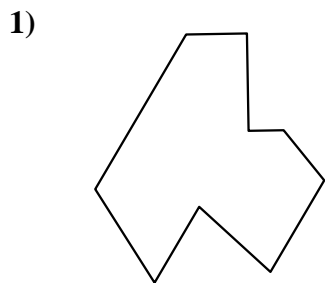




Identify the type of shape shown.

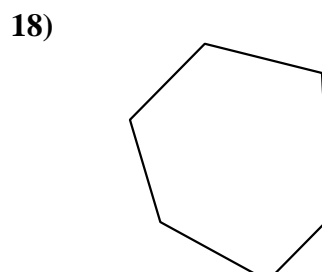
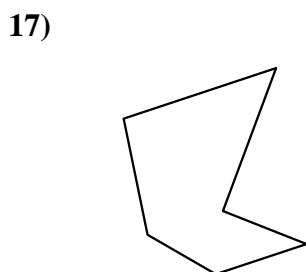

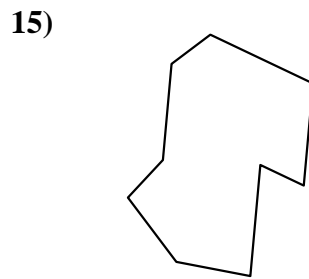
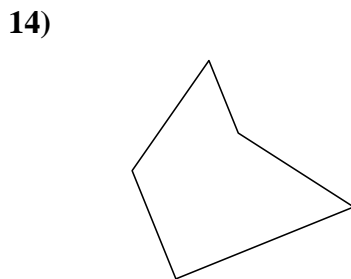
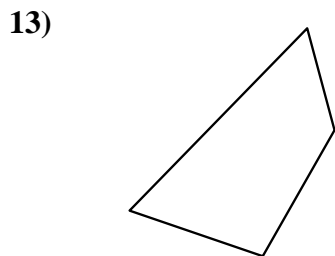
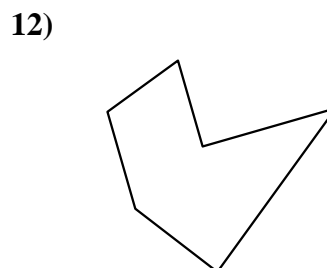
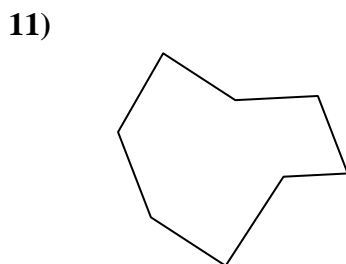
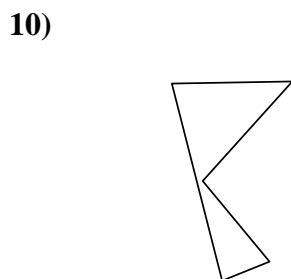

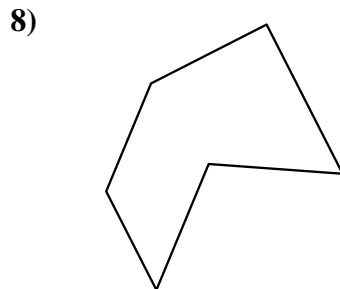
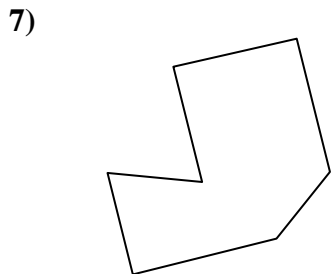
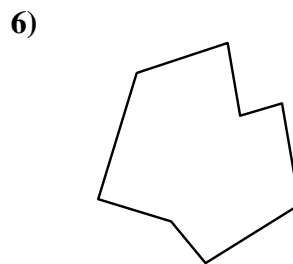


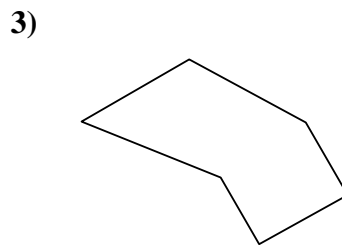

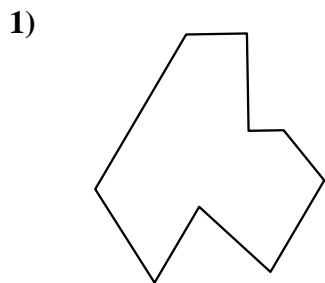
Answers



- 1. \_\_\_\_\_
- 2. \_\_\_\_\_
- 3. \_\_\_\_\_
- 4. \_\_\_\_\_
- 5. \_\_\_\_\_
- 6. \_\_\_\_\_
- 7. \_\_\_\_\_
- 8. \_\_\_\_\_
- 9. \_\_\_\_\_
- 10. \_\_\_\_\_
- 11. \_\_\_\_\_
- 12. \_\_\_\_\_
- 13. \_\_\_\_\_
- 14. \_\_\_\_\_
- 15. \_\_\_\_\_
- 16. \_\_\_\_\_
- 17. \_\_\_\_\_
- 18. \_\_\_\_\_
- 19. \_\_\_\_\_
- 20. \_\_\_\_\_
- 21. \_\_\_\_\_



Identify the type of shape shown.



Answers

1. nonagon

2. decagon

3. hexagon

4. decagon

5. decagon

6. octagon

7. heptagon

8. hexagon

9. octagon

10. pentagon

11. octagon

12. hexagon

13. quadrilateral

14. pentagon

15. nonagon

16. quadrilateral

17. hexagon

18. hexagon

19. pentagon

20. heptagon

21. nonagon