Expressing Inequalities on a Numberline

Name:

Use the numberline to express the inequality.

Ex) $X > -110$

-160 -150 -140 -130 -120 -110 -100 -90 -80 -70 -60 -50 -40

1) $X < 20$

15 16 17 18 19 20 21 22 23 24 25 26 27

2) $X \geq -96$

-101 -100 -99 -98 -97 -96 -95 -94 -93 -92 -91 -90

3) $X \leq -100$

-150 -140 -130 -120 -110 -100 -90 -80 -70 -60 -50 -40

4) $X > -30$

-80 -70 -60 -50 -40 -30 -20 -10 0 10 20

5) $X \geq 183$

176 177 178 179 180 181 182 183 184 185 186 187 188 189 190

6) $X < 31$

26 27 28 29 30 31 32 33 34 35 36

7) $X \leq -184$

-191 -190 -189 -188 -187 -186 -185 -184 -183 -182 -181 -180 -179 -178

8) $X < -33$

-38 -37 -36 -35 -34 -33 -32 -31 -30 -29 -28

9) $X > 170$

140 145 150 155 160 165 170 175 180 185 190 195

10) $X \leq 110$

75 80 85 90 95 100 105 110 115 120 125 130 135

11) $X < -167$

-174 -173 -172 -171 -170 -169 -168 -167 -166 -165 -164 -163 -162

12) $X > -170$

-200 -195 -190 -185 -180 -175 -170 -165 -160 -155 -150 -145

13) $X \leq 50$

20 25 30 35 40 45 50 55 60 65 70 75 80 85

1-10	92	85	77	69	62	54	46	38	31	23
11-13	15	8	0							

Expressing Inequalities on a Numberline Name: **Answer Key**

Use the numberline to express the inequality.

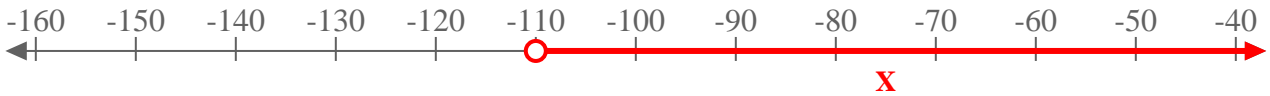

Ex) $X > -110$

1)

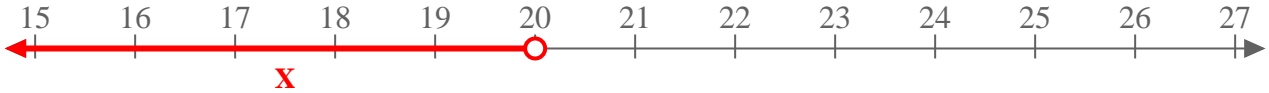

$X < 20$

2)

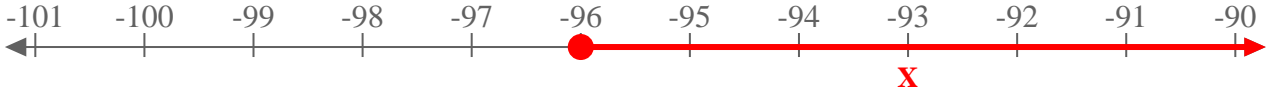

$X \geq -96$

3)

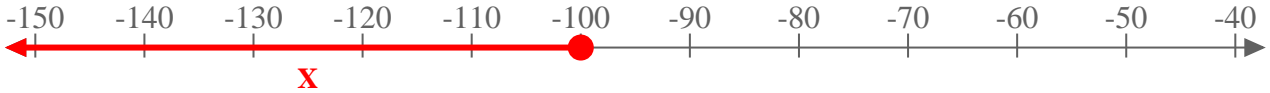

$X \leq -100$

4)

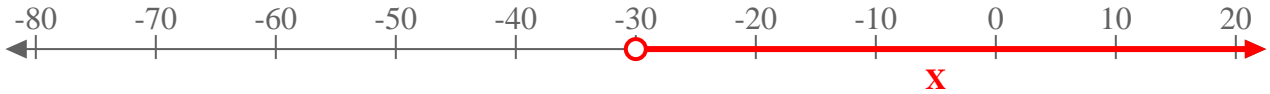

$X > -30$

5)

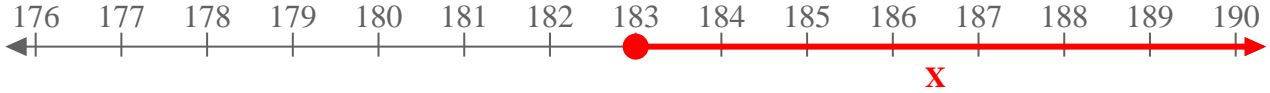

$X \geq 183$

6)

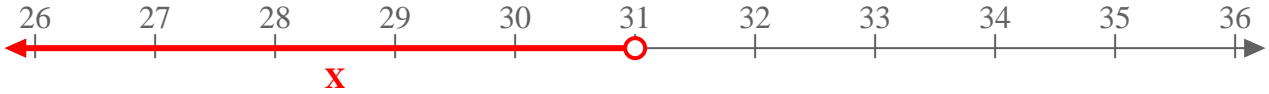

$X < 31$

7)

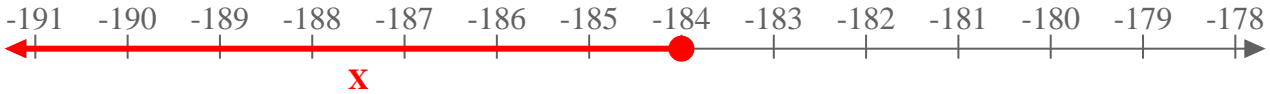

$X \leq -184$

8)

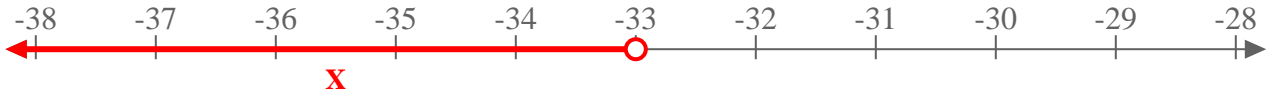

$X < -33$

9)

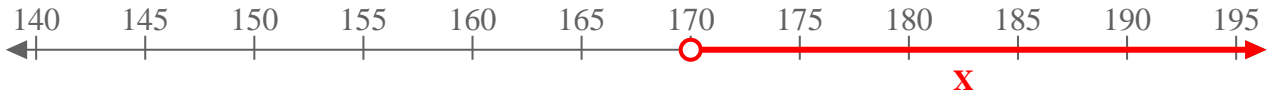

$X > 170$

10)

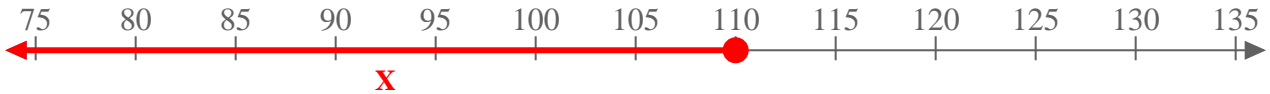

$X \leq 110$

11)

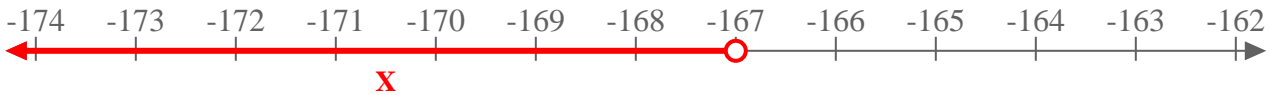

$X < -167$

12)

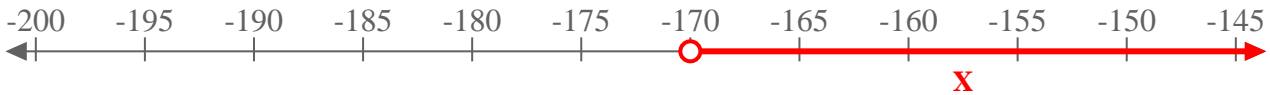

$X > -170$

13)

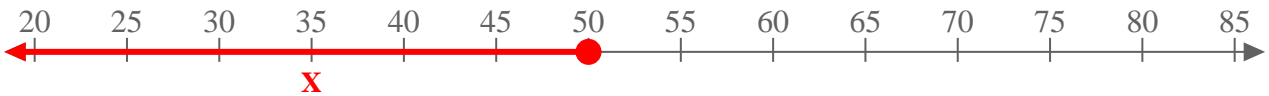

$X \leq 50$

1-10	92	85	77	69	62	54	46	38	31	23
11-13	15	8	0							