Dividing with a Numberline

Name:

Use the numberline to solve each problem. The first is marked for you.

1)

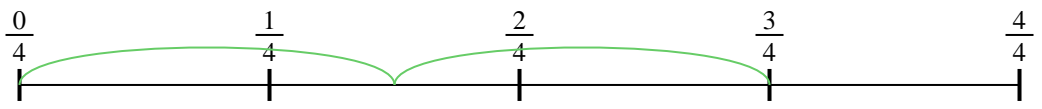

$\frac{3}{4} \div 2$

2)

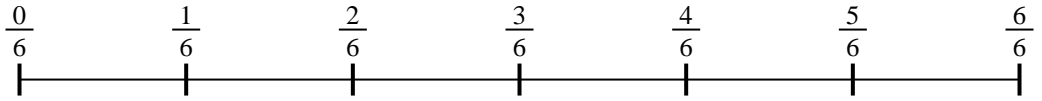

$\frac{3}{6} \div 5$

3)

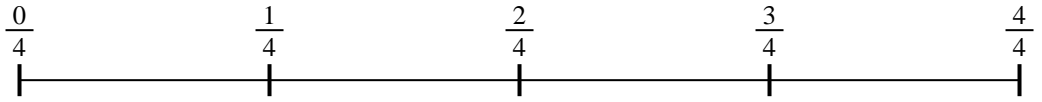

$\frac{2}{4} \div 3$

4)

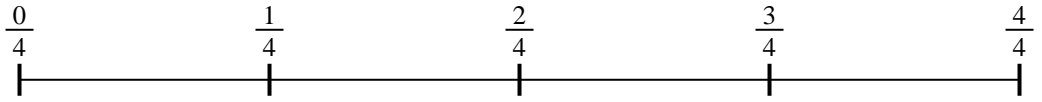

$\frac{2}{4} \div 6$

5)

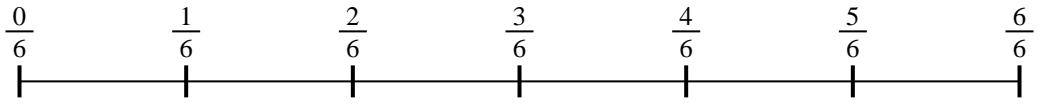

$\frac{4}{6} \div 4$

6)

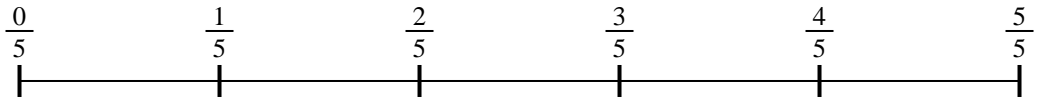

$\frac{2}{5} \div 4$

7)

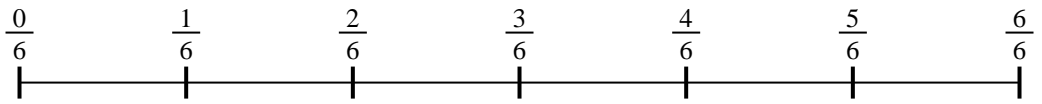

$\frac{3}{6} \div 4$

8)

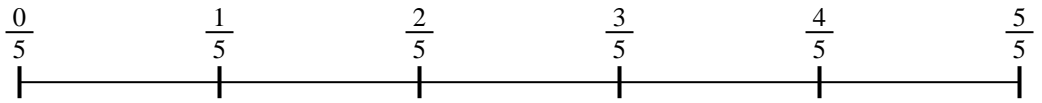

$\frac{3}{5} \div 6$

9)

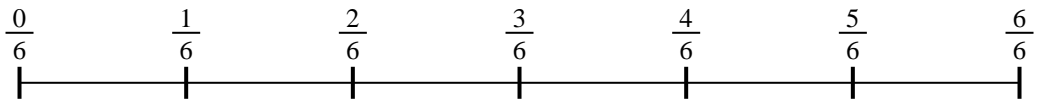

$\frac{3}{6} \div 3$

Answers

1. _____
2. _____
3. _____
4. _____
5. _____
6. _____
7. _____
8. _____
9. _____

1-9	89	78	67	56	44	33	22	11	0

Dividing with a Numberline

Name: **Answer Key**

Use the numberline to solve each problem. The first is marked for you.

1)

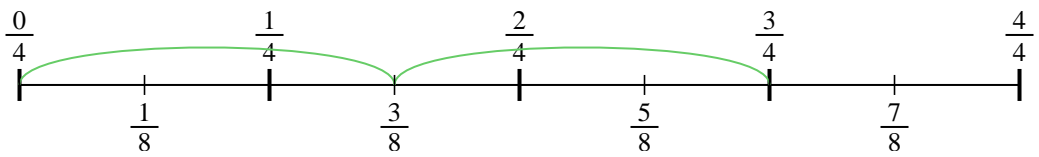

$\frac{3}{4} \div 2$

2)

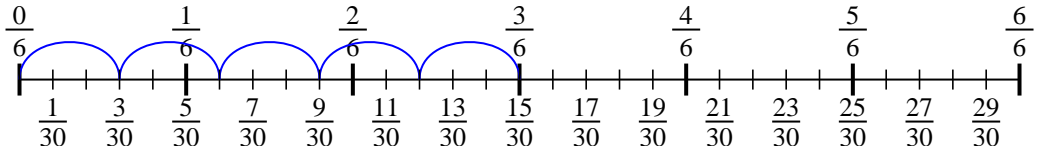

$\frac{3}{6} \div 5$

3)

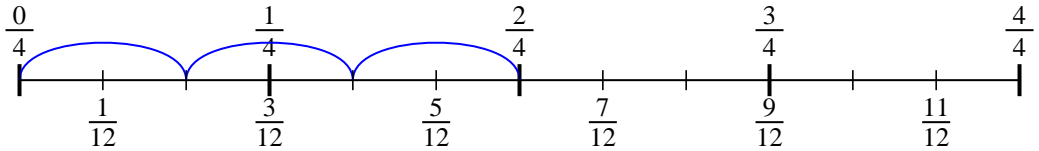

$\frac{2}{4} \div 3$

4)

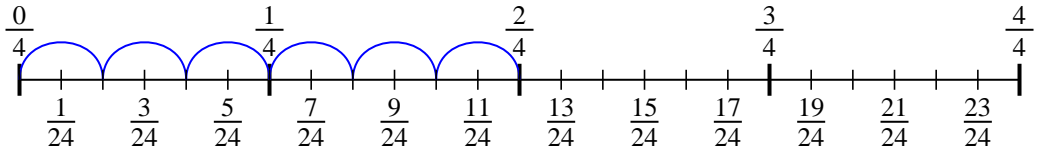

$\frac{2}{4} \div 6$

5)

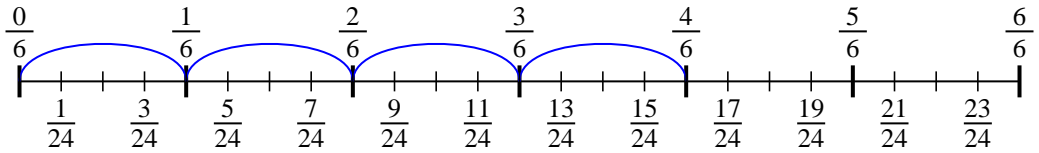

$\frac{4}{6} \div 4$

6)

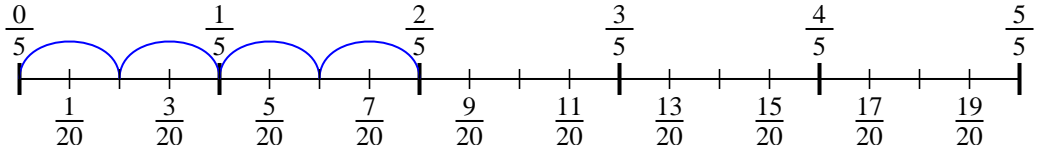

$\frac{2}{5} \div 4$

7)

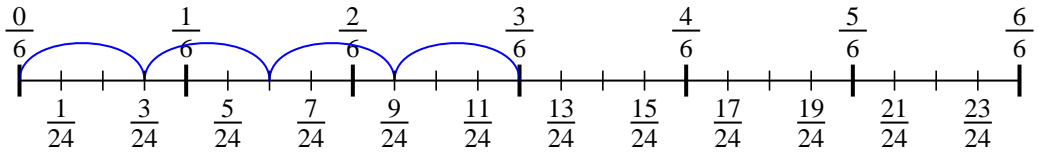

$\frac{3}{6} \div 4$

8)

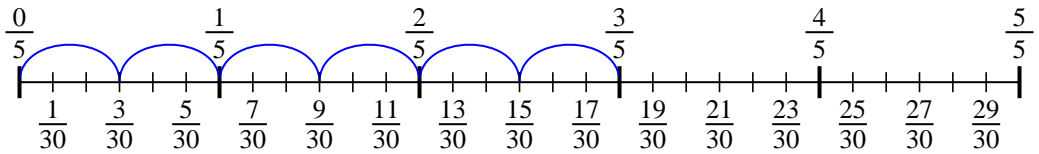

$\frac{3}{5} \div 6$

9)

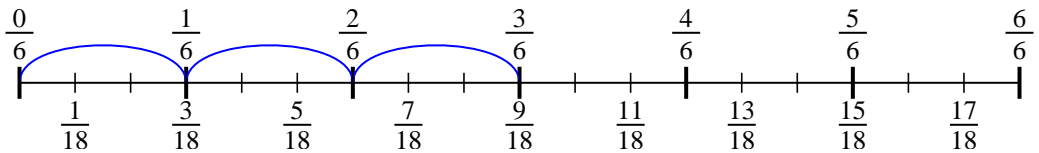

$\frac{3}{6} \div 3$

Answers

1. $\frac{3}{8}$
2. $\frac{3}{30}$
3. $\frac{2}{12}$
4. $\frac{2}{24}$
5. $\frac{4}{24}$
6. $\frac{2}{20}$
7. $\frac{3}{24}$
8. $\frac{3}{30}$
9. $\frac{3}{18}$

1-9	89	78	67	56	44	33	22	11	0

Dividing with a Numberline

Name:

Use the numberline to solve each problem. The first is marked for you.

$^{3}/_{24}$	$^{3}/_{30}$	$^{2}/_{20}$	$^{3}/_{30}$
$^{4}/_{24}$	$^{2}/_{12}$	$^{3}/_{8}$	$^{2}/_{24}$
$^{3}/_{18}$			

1)

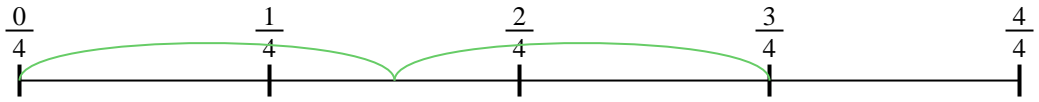

$^{3}/_{4} \div 2$

2)

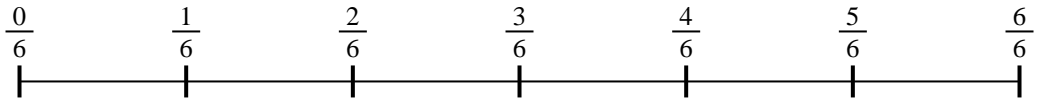

$^{3}/_{6} \div 5$

3)

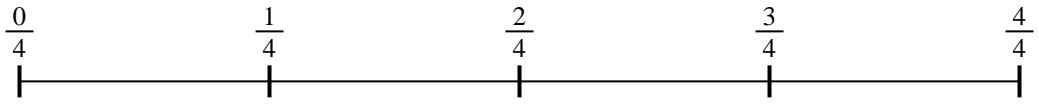

$^{2}/_{4} \div 3$

4)

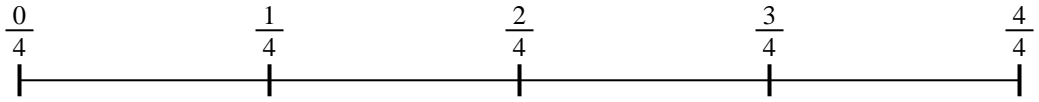

$^{2}/_{4} \div 6$

5)

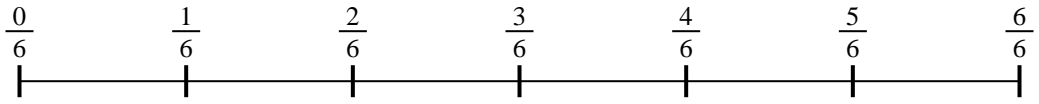

$^{4}/_{6} \div 4$

6)

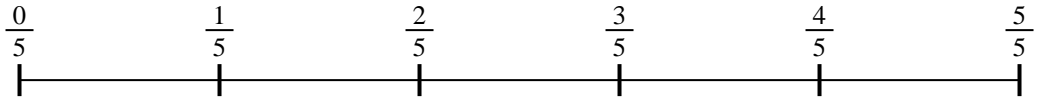

$^{2}/_{5} \div 4$

7)

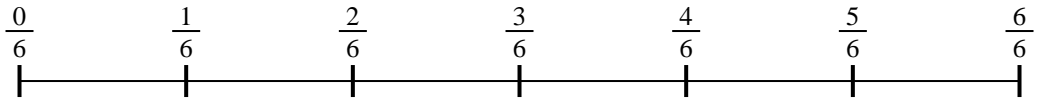

$^{3}/_{6} \div 4$

8)

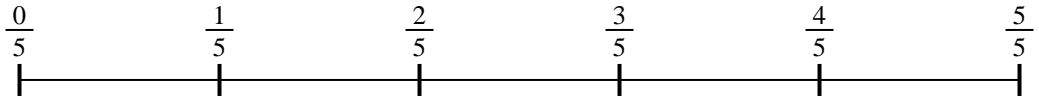

$^{3}/_{5} \div 6$

9)

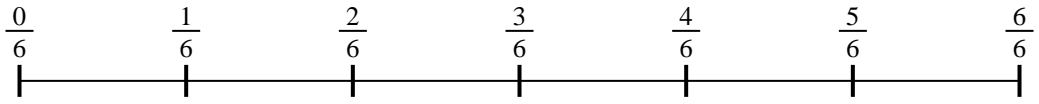

$^{3}/_{6} \div 3$

Answers

1. _____
2. _____
3. _____
4. _____
5. _____
6. _____
7. _____
8. _____
9. _____

1-9	89	78	67	56	44	33	22	11	0