Naming Fractions

Name:

Determine which letter best describes the shaded portion.

1)

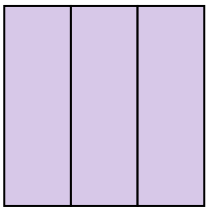

A. one-half
B. three-thirds
C. three-quarters

2)

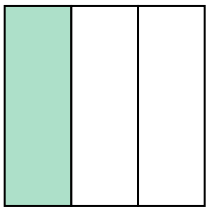

A. one-third
B. three-quarters
C. two-halves

3)

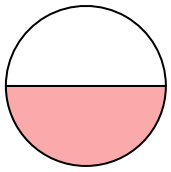

A. two-halves
B. one-half
C. one-fourth

4)

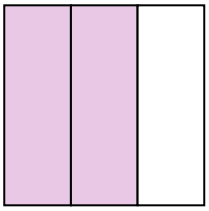

A. one-half
B. one-fourth
C. two-thirds

5)

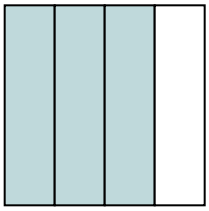

A. three-quarters
B. one-fourth
C. two-halves

6)

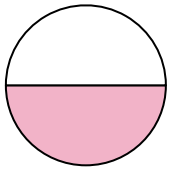

A. one-half
B. three-fourths
C. two-halves

7)

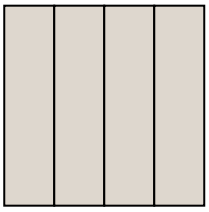

A. two-halves
B. two-fourths
C. four-quarters

8)

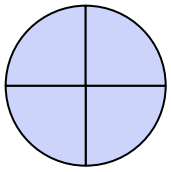

A. three-quarters
B. four-fourths
C. one-half

9)

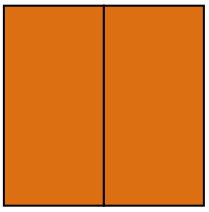

A. one-half
B. two-halves
C. one-fourth

10)

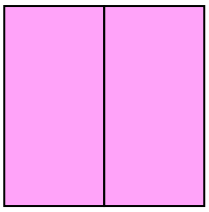

A. two-halves
B. one-fourth
C. four-fourths

11)

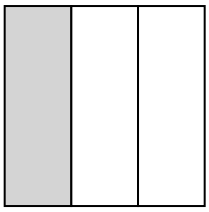

A. three-fourths
B. two-quarters
C. one-third

12)

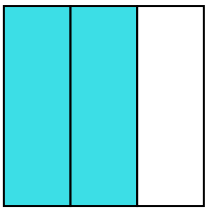

A. two-thirds
B. four-fourths
C. one-half

Answers

1. _____
2. _____
3. _____
4. _____
5. _____
6. _____
7. _____
8. _____
9. _____
10. _____
11. _____
12. _____

1-10	92	83	75	67	58	50	42	33	25	17
11-12	8	0								

Naming Fractions

Name: **Answer Key**

Determine which letter best describes the shaded portion.

1)

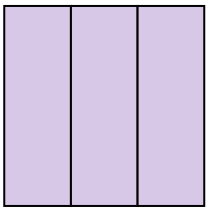

A. one-half
B. three-thirds
C. three-quarters

2)

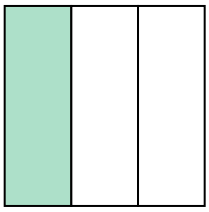

A. one-third
B. three-quarters
C. two-halves

3)

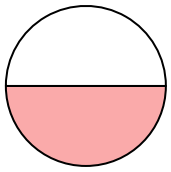

A. two-halves
B. one-half
C. one-fourth

4)

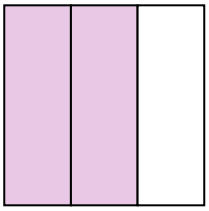

A. one-half
B. one-fourth
C. two-thirds

5)

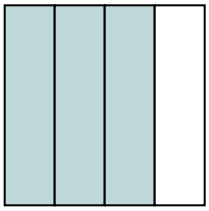

A. three-quarters
B. one-fourth
C. two-halves

6)

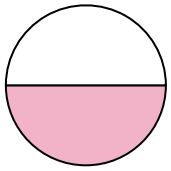

A. one-half
B. three-fourths
C. two-halves

7)

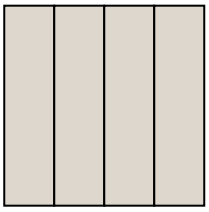

A. two-halves
B. two-fourths
C. four-quarters

8)

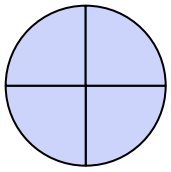

A. three-quarters
B. four-fourths
C. one-half

9)

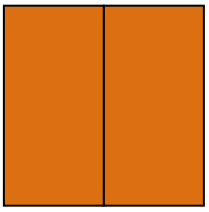

A. one-half
B. two-halves
C. one-fourth

10)

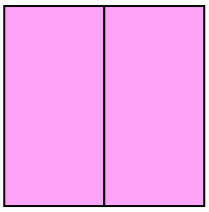

A. two-halves
B. one-fourth
C. four-fourths

11)

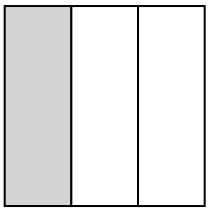

A. three-fourths
B. two-quarters
C. one-third

12)

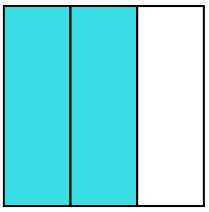

A. two-thirds
B. four-fourths
C. one-half

Answers

1. B
2. A
3. B
4. C
5. A
6. A
7. C
8. B
9. B
10. A
11. C
12. A

1-10	92	83	75	67	58	50	42	33	25	17
11-12	8	0								