Expressing Fractions as Words

Name:

Write the shaded amount in word form.

Ex)

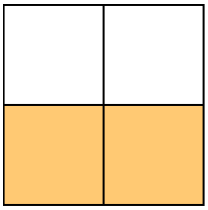

1)

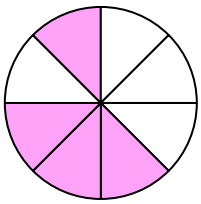

2)

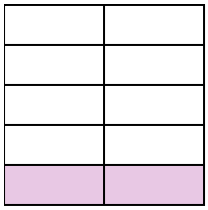

3)

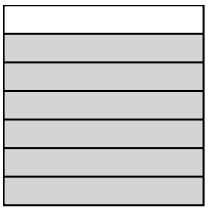

4)

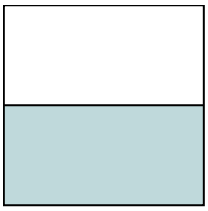

5)

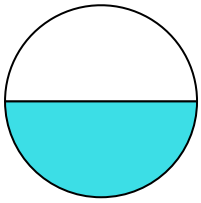

6)

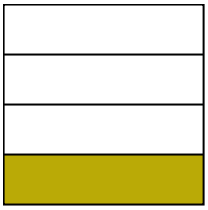

7)

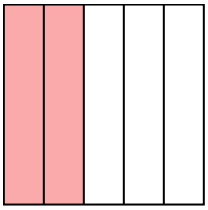

8)

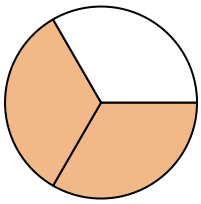

9)

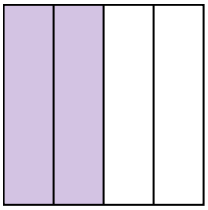

10)

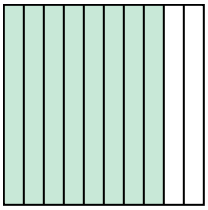

11)

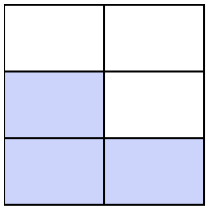

12)

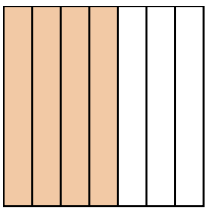

13)

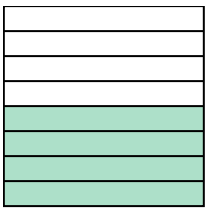

14)

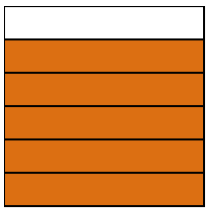

Answers

Ex. two-thirds

1. _____
2. _____
3. _____
4. _____
5. _____
6. _____
7. _____
8. _____
9. _____
10. _____
11. _____
12. _____
13. _____
14. _____

1-10	93	86	79	71	64	57	50	43	36	29
11-14	21	14	7	0						

Expressing Fractions as Words

Name: **Answer Key**

Write the shaded amount in word form.

Ex)

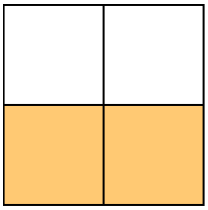

1)

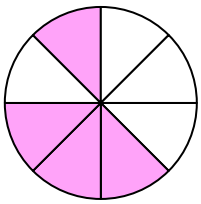

2)

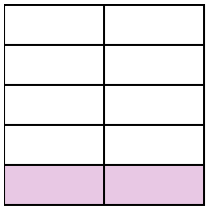

3)

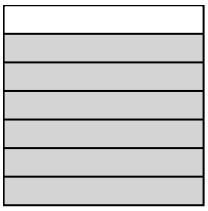

4)

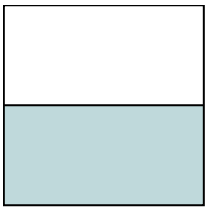

5)

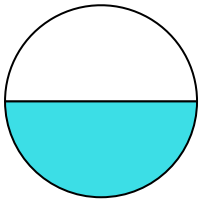

6)

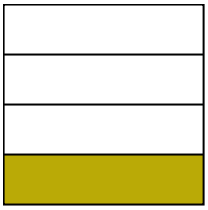

7)

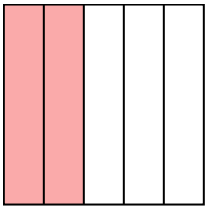

8)

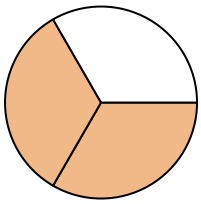

9)

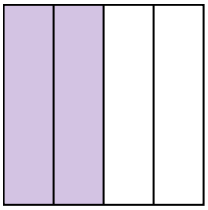

10)

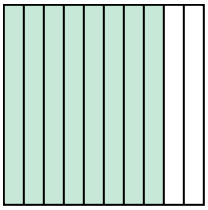

11)

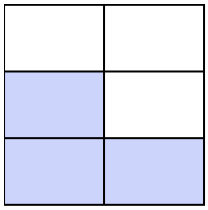

12)

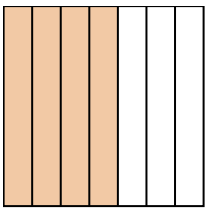

13)

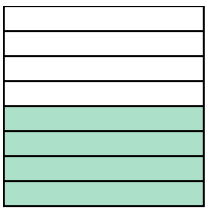

14)

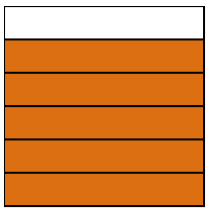

Answers

Ex. two-thirds

1. four-eighths
2. two-ninths
3. six-sevenths
4. one-half
5. one-half
6. one-fourth
7. two-fifths
8. two-thirds
9. two-fourths
10. eight-tenths
11. three-fifths
12. four-sevenths
13. four-eighths
14. five-sixths

1-10	93	86	79	71	64	57	50	43	36	29
11-14	21	14	7	0						