# Addition With Tape Diagram

Name:

**Solve each problem.**

**1)** Nancy received 19 text messages before noon and another 44 after noon. How many text messages did Nancy receive total?

**2)** At the arcade Edward had won 34 tickets. Later he won 26 more tickets. How many tickets did Edward have total?

**3)** Gwen had 21 DS games and her friend had 27 games. How many do they have total?

**4)** A store has 30 shirts. Later they got in 47 more shirts. How many shirts does the store have now?

**5)** Rachel had 17 pieces of candy. Her friend gave her 31 more pieces. How many pieces of candy did Rachel have total?

**6)** Jerry had 12 dollars saved up. After doing some chores his mother gave him another 33 dollars. How much money does he have total?

**7)** A farmer planted 41 seeds on Wednesday and another 12 seeds on Thursday. How many seeds did he plant total?

**Answers**

1. _____
2. _____
3. _____
4. _____
5. _____
6. _____
7. _____



| 1-7 | 86 | 71 | 57 | 43 | 29 | 14 | 0 |
|---|---|---|---|---|---|---|---|

# Addition With Tape Diagram

Name: **Answer Key**

**Solve each problem.**

**1)**

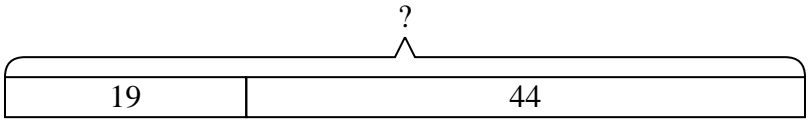

Nancy received 19 text messages before noon and another 44 after noon. How many text messages did Nancy receive total?

**2)**

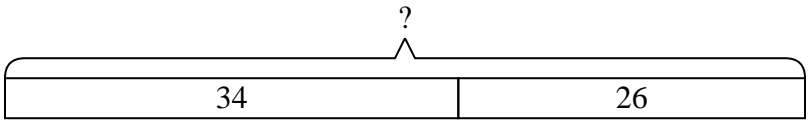

At the arcade Edward had won 34 tickets. Later he won 26 more tickets. How many tickets did Edward have total?

**3)**

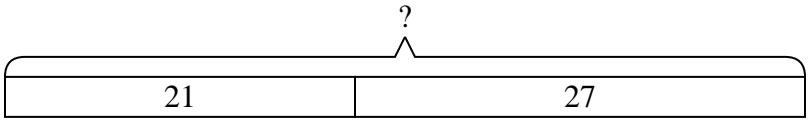

Gwen had 21 DS games and her friend had 27 games. How many do they have total?

**4)**

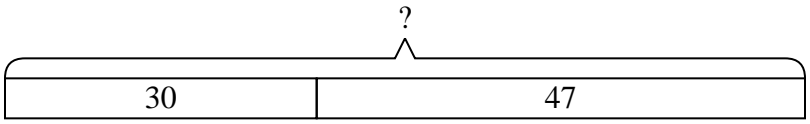

A store has 30 shirts. Later they got in 47 more shirts. How many shirts does the store have now?

**5)**

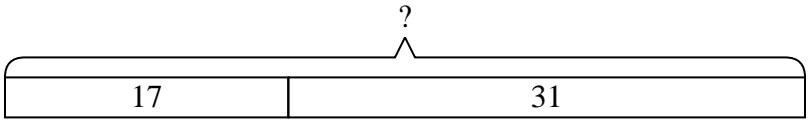

Rachel had 17 pieces of candy. Her friend gave her 31 more pieces. How many pieces of candy did Rachel have total?

**6)**

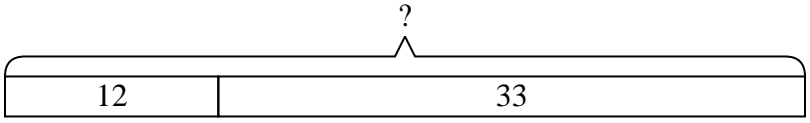

Jerry had 12 dollars saved up. After doing some chores his mother gave him another 33 dollars. How much money does he have total?

**7)**

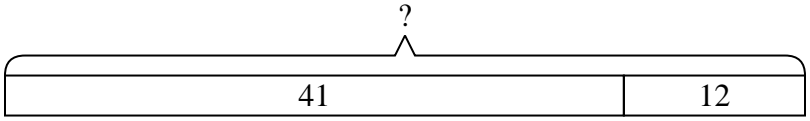

A farmer planted 41 seeds on Wednesday and another 12 seeds on Thursday. How many seeds did he plant total?

**Answers**

1. **63**
2. **60**
3. **48**
4. **77**
5. **48**
6. **45**
7. **53**