Reading a Scale

Name:

Use the scale to answer each question.

1)

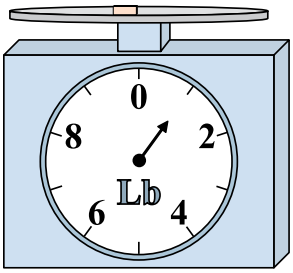

If you have 4 blocks that are the same weight, how many pounds total do the blocks weigh?

2)

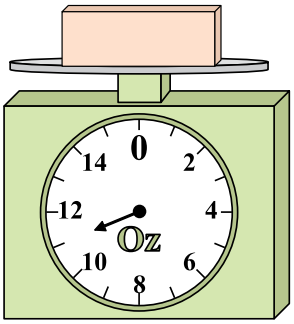

What is the weight (in ounces) of the block?

3)

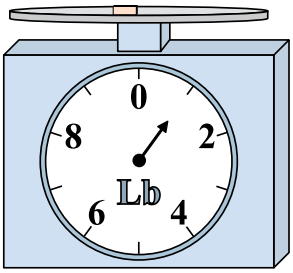

What is the weight (in pounds) of the block?

4)

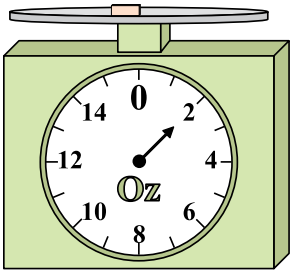

If the block shown were 5 ounces heavier, how much would it weigh?

5)

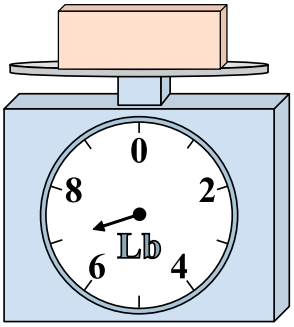

What is the weight (in pounds) of the block?

6)

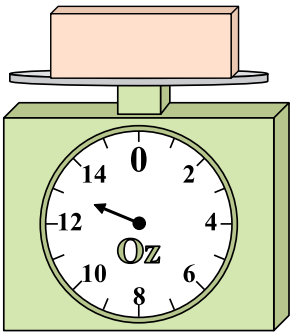

If the block shown were 11 ounces lighter, how much would it weigh?

7)

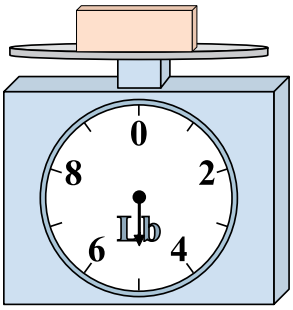

If the block shown were 4 pounds lighter, how much would it weigh?

8)

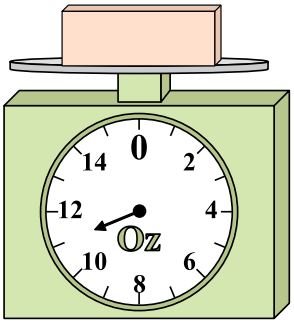

If you have 4 blocks that are the same weight, how many ounces total do the blocks weigh?

9)

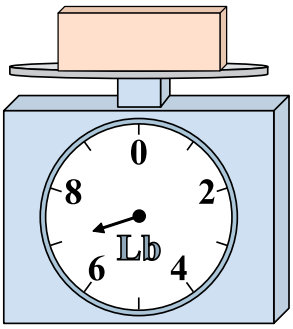

If the block shown were 6 pounds heavier, how much would it weigh?

Answers

1. _____
2. _____
3. _____
4. _____
5. _____
6. _____
7. _____
8. _____
9. _____

1-9	89	78	67	56	44	33	22	11	0

Reading a Scale

Name: **Answer Key**

Use the scale to answer each question.

1)

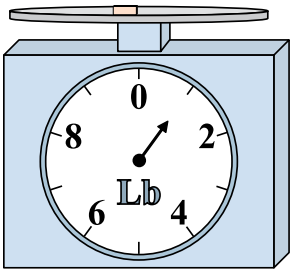

If you have 4 blocks that are the same weight, how many pounds total do the blocks weigh?

2)

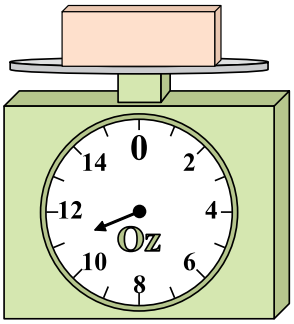

What is the weight (in ounces) of the block?

3)

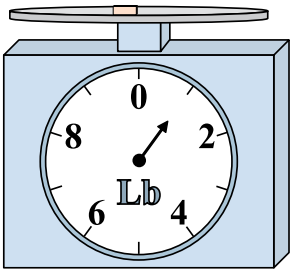

What is the weight (in pounds) of the block?

4)

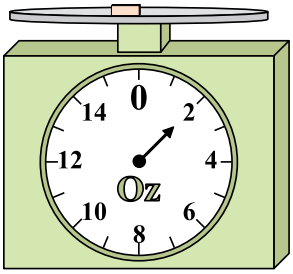

If the block shown were 5 ounces heavier, how much would it weigh?

5)

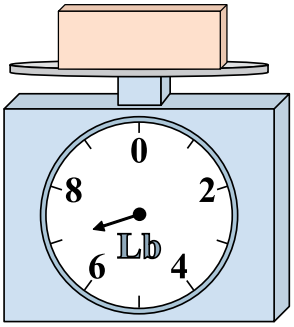

What is the weight (in pounds) of the block?

6)

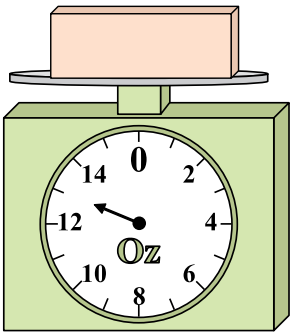

If the block shown were 11 ounces lighter, how much would it weigh?

7)

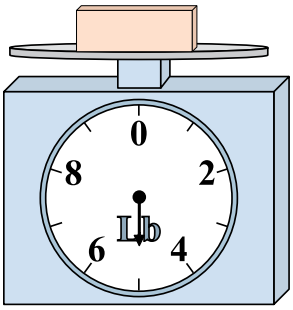

If the block shown were 4 pounds lighter, how much would it weigh?

8)

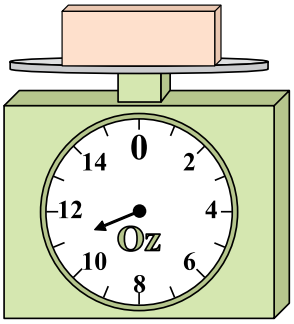

If you have 4 blocks that are the same weight, how many ounces total do the blocks weigh?

9)

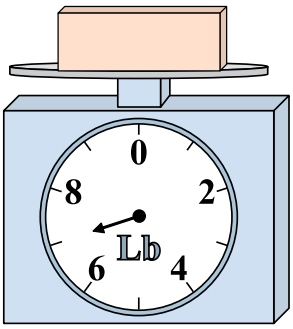

If the block shown were 6 pounds heavier, how much would it weigh?

Answers

1. 4
2. 11
3. 1
4. 7
5. 7
6. 2
7. 1
8. 44
9. 13

1-9	89	78	67	56	44	33	22	11	0