Identifying Lines

Name:

Use 'parallel', 'perp'(perpendicular) or 'inter'(intersecting) to describe the lines.

1)

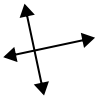

2)

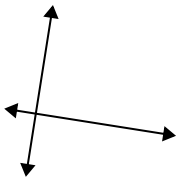

3)

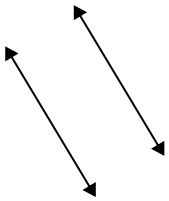

4)

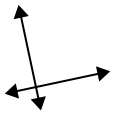

5)

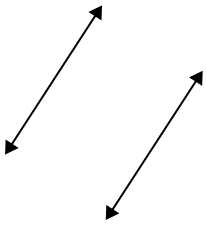

6)

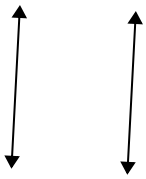

7)

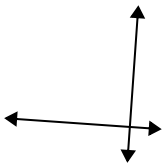

8)

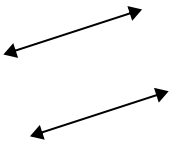

9)

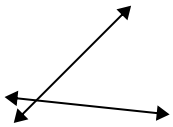

10)

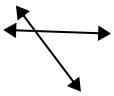

11)

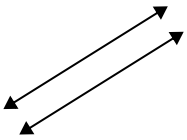

12)

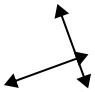

13)

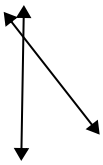

14)

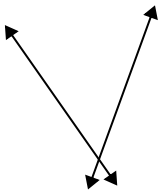

15)

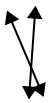

Answers

1. _____
2. _____
3. _____
4. _____
5. _____
6. _____
7. _____
8. _____
9. _____
10. _____
11. _____
12. _____
13. _____
14. _____
15. _____

1-10	93	87	80	73	67	60	53	47	40	33
11-15	27	20	13	7	0					

Identifying Lines

Name: **Answer Key**

Use 'parallel', 'perp'(perpendicular) or 'inter'(intersecting) to describe the lines.

1)

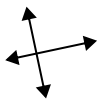

2)

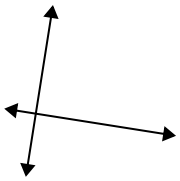

3)

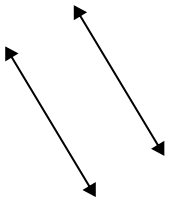

4)

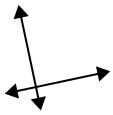

5)

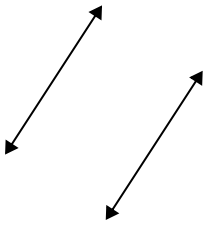

6)

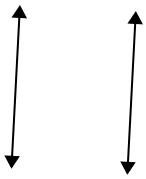

7)

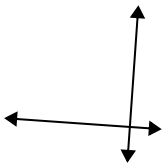

8)

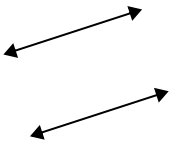

9)

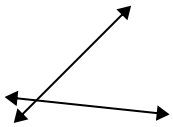

10)

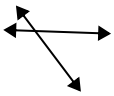

11)

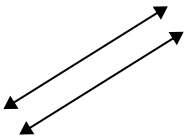

12)

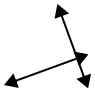

13)

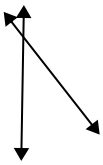

14)

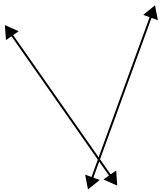

15)

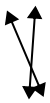

Answers

1. perp & inter
2. perp & inter
3. parallel
4. perp & inter
5. parallel
6. parallel
7. perp & inter
8. parallel
9. inter
10. inter
11. parallel
12. perp & inter
13. inter
14. inter
15. inter

1-10	93	87	80	73	67	60	53	47	40	33
11-15	27	20	13	7	0					