Dividing with a Numberline

Name:

Use the numberline to solve each problem. The first is marked for you.

1)

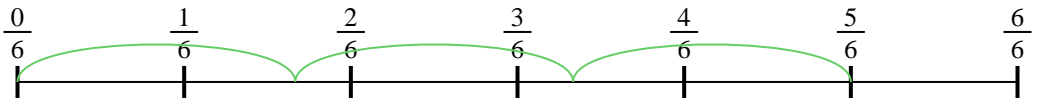

$\frac{5}{6} \div 3$

2)

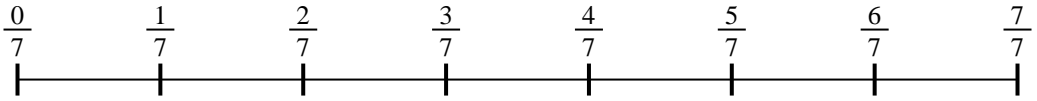

$\frac{4}{7} \div 4$

3)

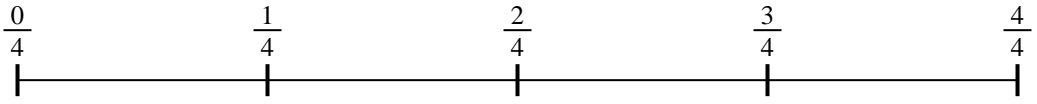

$\frac{2}{4} \div 5$

4)

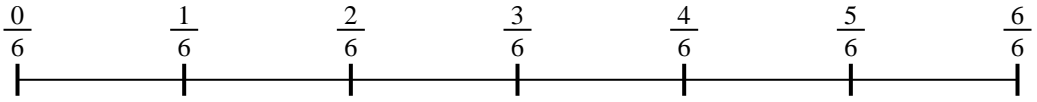

$\frac{5}{6} \div 6$

5)

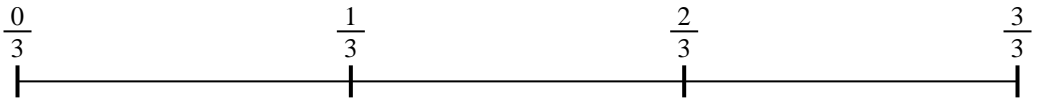

$\frac{2}{3} \div 4$

6)

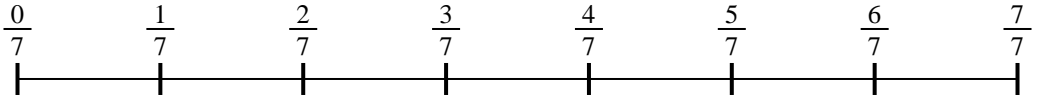

$\frac{5}{7} \div 4$

7)

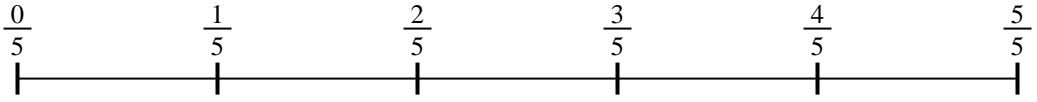

$\frac{3}{5} \div 3$

8)

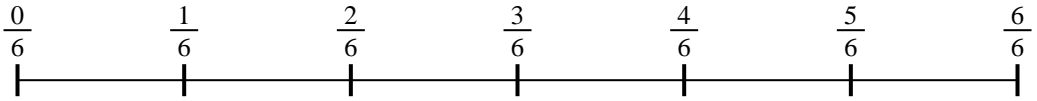

$\frac{2}{6} \div 3$

9)

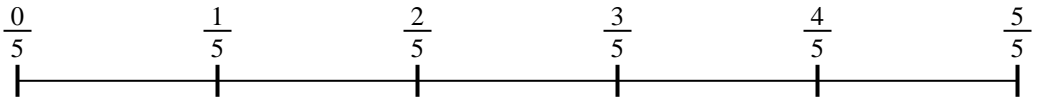

$\frac{3}{5} \div 5$

Answers

1. _____
2. _____
3. _____
4. _____
5. _____
6. _____
7. _____
8. _____
9. _____

1-9	89	78	67	56	44	33	22	11	0

Dividing with a Numberline

Name: **Answer Key**

Use the numberline to solve each problem. The first is marked for you.

1)

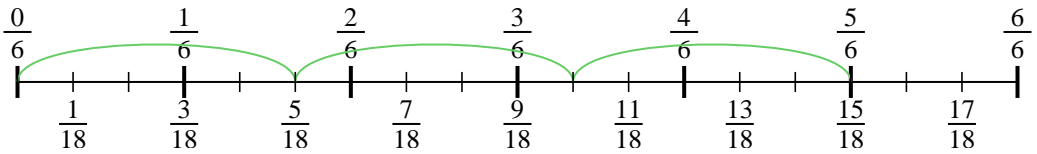

$\frac{5}{6} \div 3$

2)

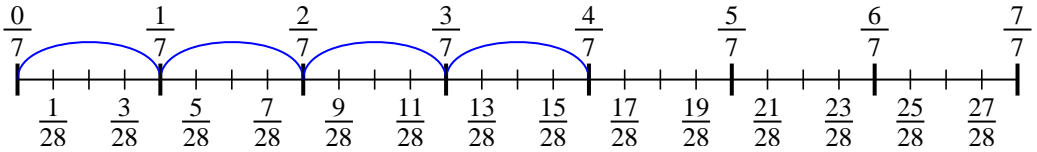

$\frac{4}{7} \div 4$

3)

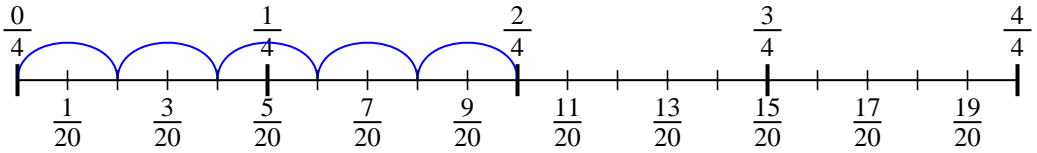

$\frac{2}{4} \div 5$

4)

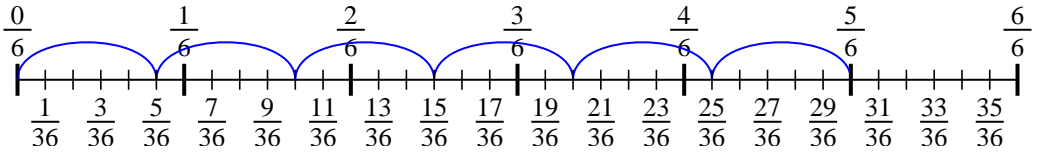

$\frac{5}{6} \div 6$

5)

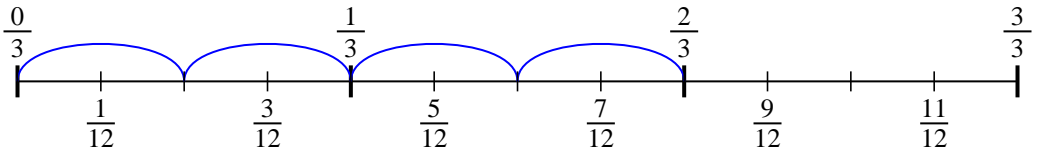

$\frac{2}{3} \div 4$

6)

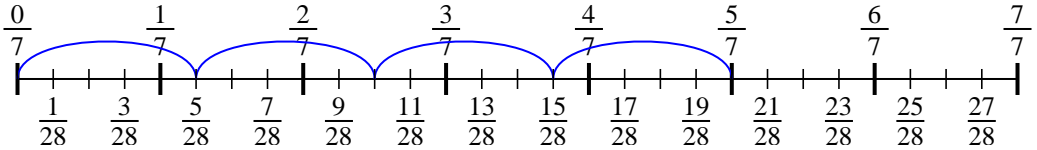

$\frac{5}{7} \div 4$

7)

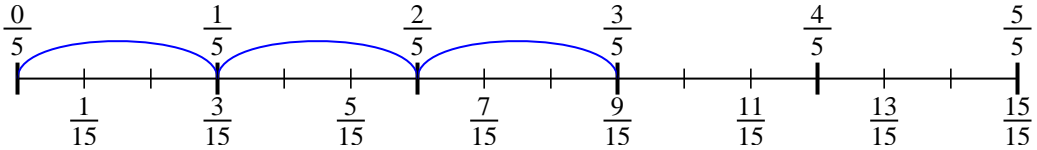

$\frac{3}{5} \div 3$

8)

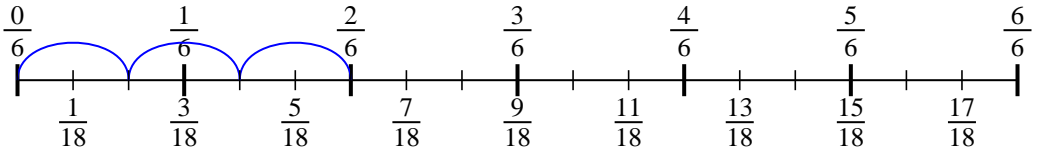

$\frac{2}{6} \div 3$

9)

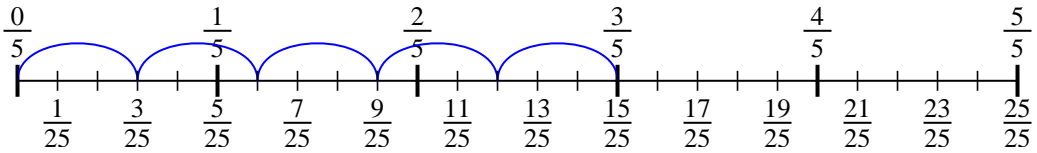

$\frac{3}{5} \div 5$

Answers

1. $\frac{5}{18}$
2. $\frac{4}{28}$
3. $\frac{2}{20}$
4. $\frac{5}{36}$
5. $\frac{2}{12}$
6. $\frac{5}{28}$
7. $\frac{3}{15}$
8. $\frac{2}{18}$
9. $\frac{3}{25}$

1-9	89	78	67	56	44	33	22	11	0

Dividing with a Numberline

Name:

Use the numberline to solve each problem. The first is marked for you.

$^{2}/_{20}$	$^{2}/_{18}$	$^{3}/_{15}$	$^{4}/_{28}$
$^{5}/_{36}$	$^{5}/_{28}$	$^{5}/_{18}$	$^{3}/_{25}$
$^{2}/_{12}$			

1)

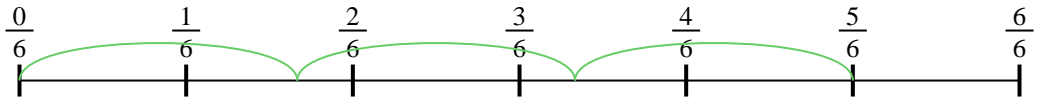

$^{5}/_{6} \div 3$

2)

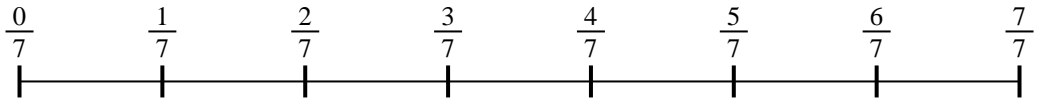

$^{4}/_{7} \div 4$

3)

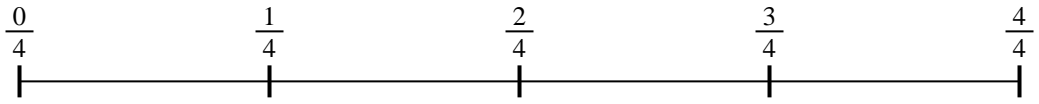

$^{2}/_{4} \div 5$

4)

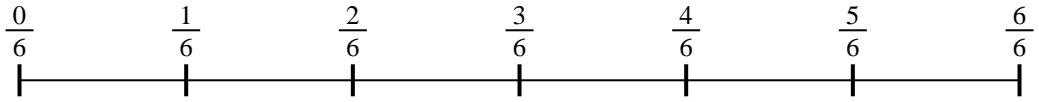

$^{5}/_{6} \div 6$

5)

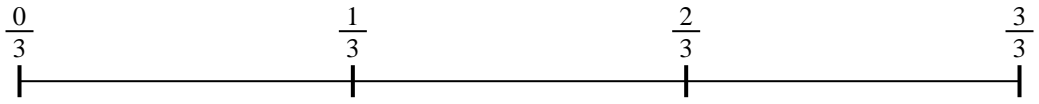

$^{2}/_{3} \div 4$

6)

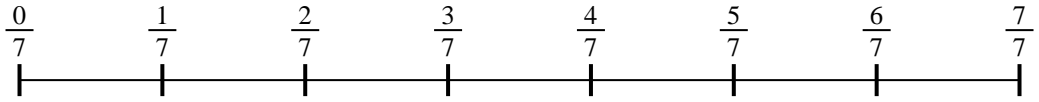

$^{5}/_{7} \div 4$

7)

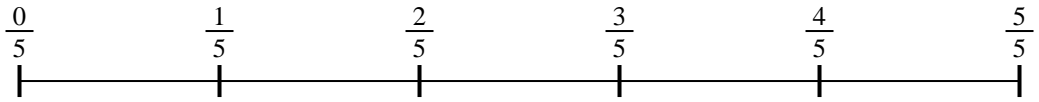

$^{3}/_{5} \div 3$

8)

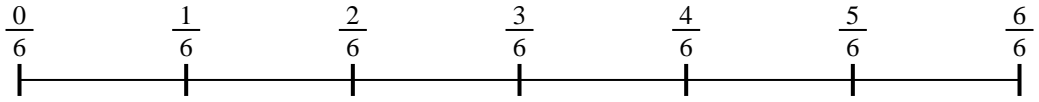

$^{2}/_{6} \div 3$

9)

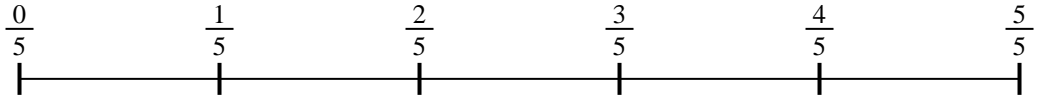

$^{3}/_{5} \div 5$

Answers

1. _____
2. _____
3. _____
4. _____
5. _____
6. _____
7. _____
8. _____
9. _____

1-9	89	78	67	56	44	33	22	11	0