Dividing with a Numberline

Name:

**Use the numberline to solve each problem. The first is marked for you.**

**1)**

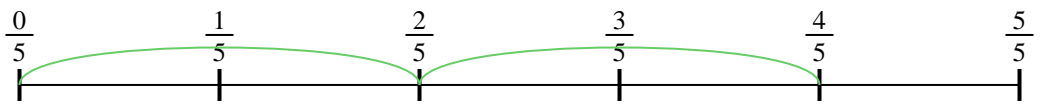

$\frac{4}{5} \div 2$

**2)**

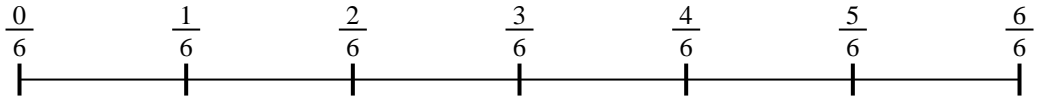

$\frac{5}{6} \div 2$

**3)**

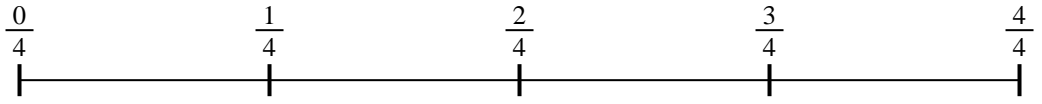

$\frac{3}{4} \div 4$

**4)**

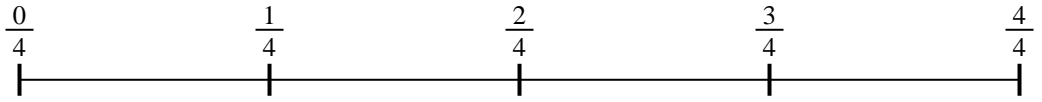

$\frac{3}{4} \div 3$

**5)**

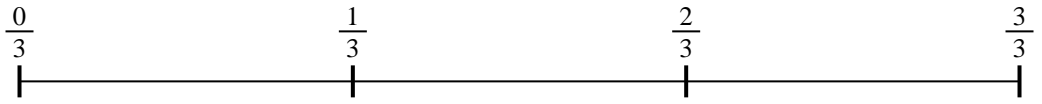

$\frac{2}{3} \div 3$

**6)**

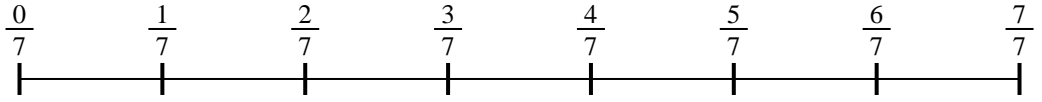

$\frac{6}{7} \div 6$

**7)**

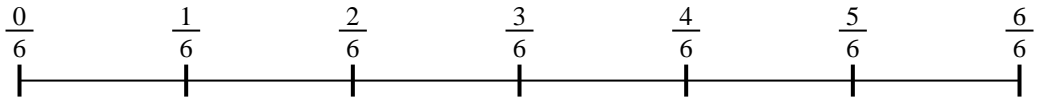

$\frac{4}{6} \div 3$

**8)**

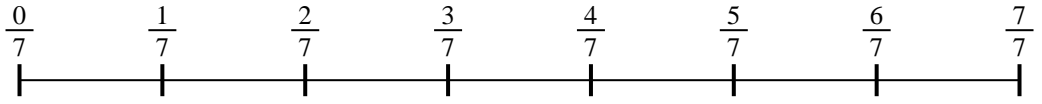

$\frac{6}{7} \div 2$

**9)**

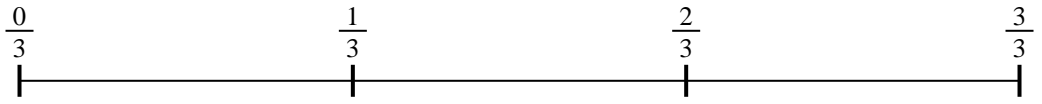

$\frac{2}{3} \div 5$

**Answers**

1. _____
2. _____
3. _____
4. _____
5. _____
6. _____
7. _____
8. _____
9. _____



| 1-9 | 89 | 78 | 67 | 56 | 44 | 33 | 22 | 11 | 0 |
|---|---|---|---|---|---|---|---|---|---|

Dividing with a Numberline

Name: **Answer Key**

**Use the numberline to solve each problem. The first is marked for you.**

**1)**

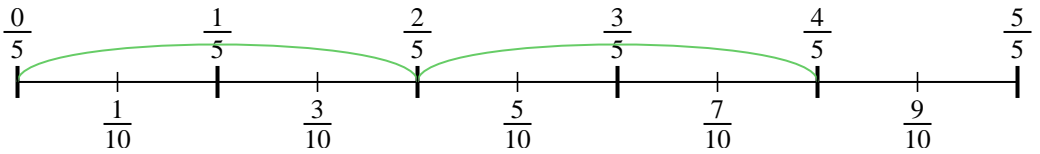

$\frac{4}{5} \div 2$

**2)**

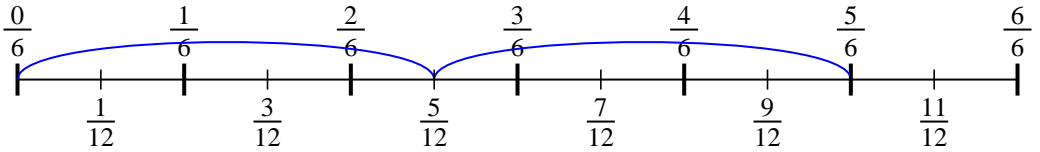

$\frac{5}{6} \div 2$

**3)**

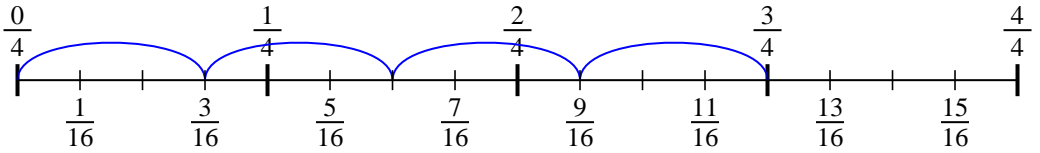

$\frac{3}{4} \div 4$

**4)**

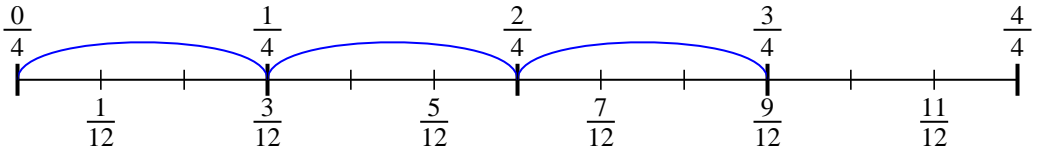

$\frac{3}{4} \div 3$

**5)**

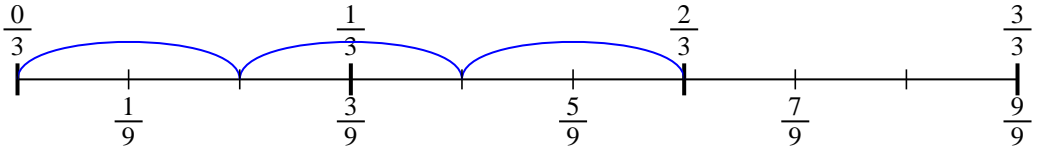

$\frac{2}{3} \div 3$

**6)**

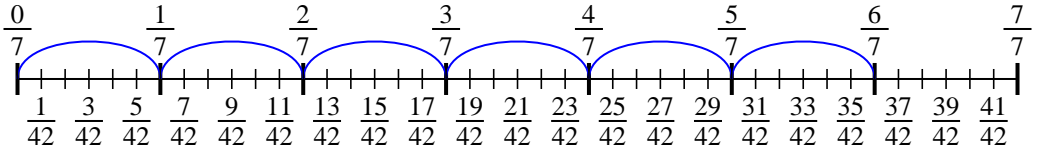

$\frac{6}{7} \div 6$

**7)**

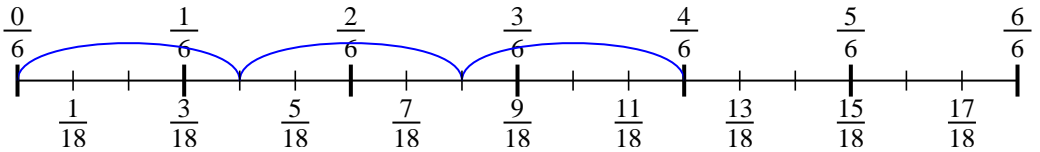

$\frac{4}{6} \div 3$

**8)**

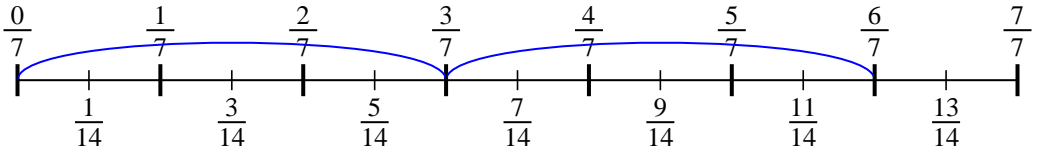

$\frac{6}{7} \div 2$

**9)**

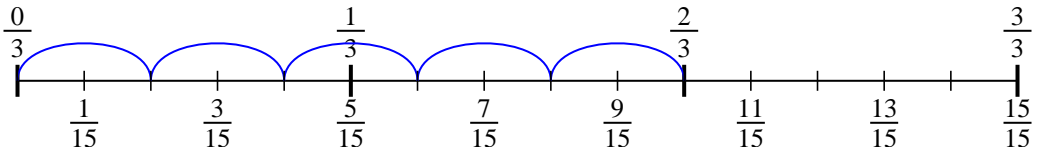

$\frac{2}{3} \div 5$

**Answers**

1. $\frac{4}{10}$
2. $\frac{5}{12}$
3. $\frac{3}{16}$
4. $\frac{3}{12}$
5. $\frac{2}{9}$
6. $\frac{6}{42}$
7. $\frac{4}{18}$
8. $\frac{6}{14}$
9. $\frac{2}{15}$

| | | | | | | | | | |
|---|---|---|---|---|---|---|---|---|---|
| 1-9 | 89 | 78 | 67 | 56 | 44 | 33 | 22 | 11 | 0 |

Dividing with a Numberline

Name:

**Use the numberline to solve each problem. The first is marked for you.**

| | | | |
|---|---|---|---|
| $^{6}/_{14}$ | $^{4}/_{10}$ | $^{3}/_{12}$ | $^{2}/_{9}$ |
| $^{2}/_{15}$ | $^{6}/_{42}$ | $^{4}/_{18}$ | $^{3}/_{16}$ |
| $^{5}/_{12}$ | | | |

**1)**

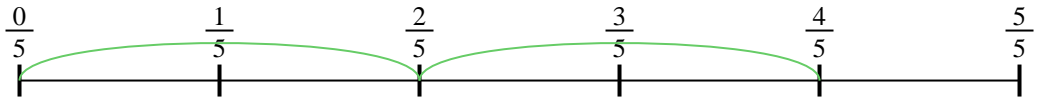

$^{4}/_{5} \div 2$

**2)**

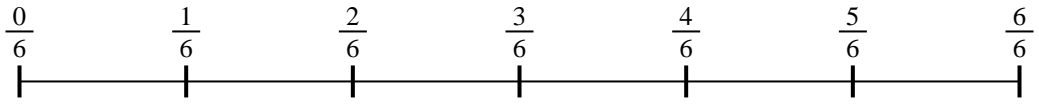

$^{5}/_{6} \div 2$

**3)**

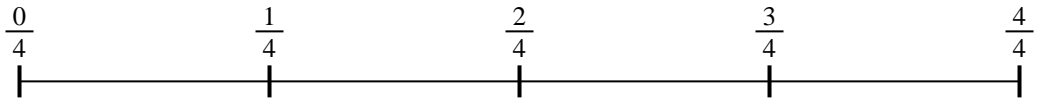

$^{3}/_{4} \div 4$

**4)**

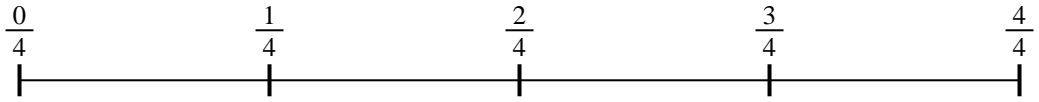

$^{3}/_{4} \div 3$

**5)**

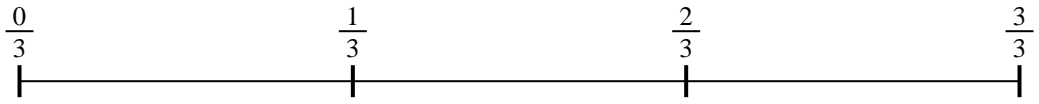

$^{2}/_{3} \div 3$

**6)**

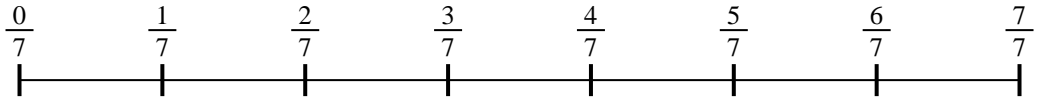

$^{6}/_{7} \div 6$

**7)**

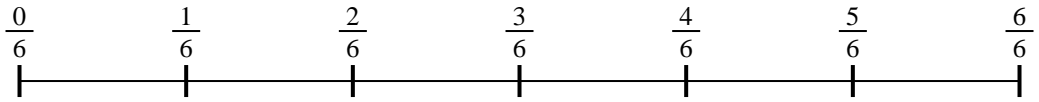

$^{4}/_{6} \div 3$

**8)**

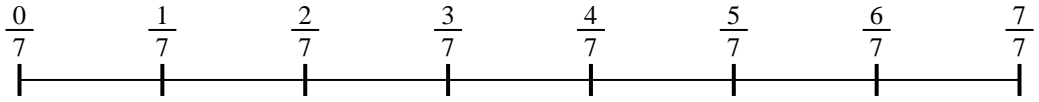

$^{6}/_{7} \div 2$

**9)**

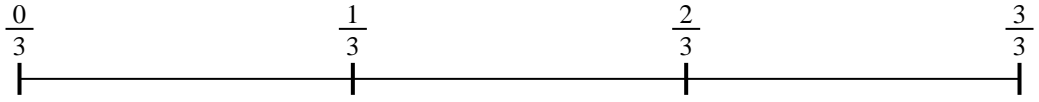

$^{2}/_{3} \div 5$

**Answers**

1. _____
2. _____
3. _____
4. _____
5. _____
6. _____
7. _____
8. _____
9. _____



| 1-9 | 89 | 78 | 67 | 56 | 44 | 33 | 22 | 11 | 0 |
|---|---|---|---|---|---|---|---|---|---|