Matching Addition

Name:

Express the visual problem as an equation with answer.

1) 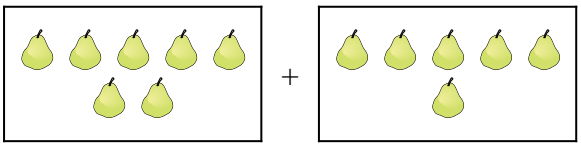

2) 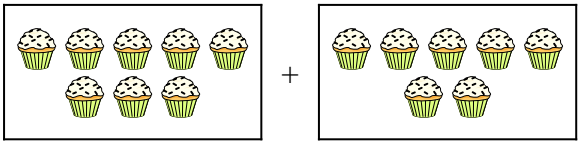

3) 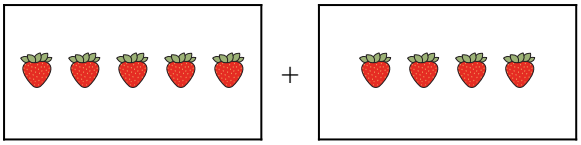

4) 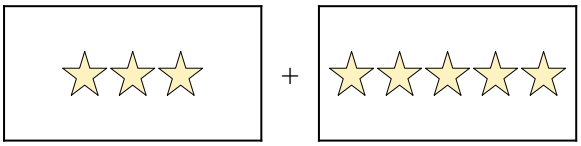

5) 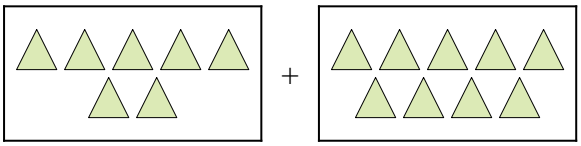

6) 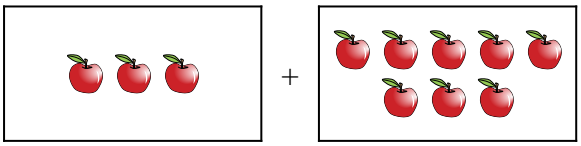

7) 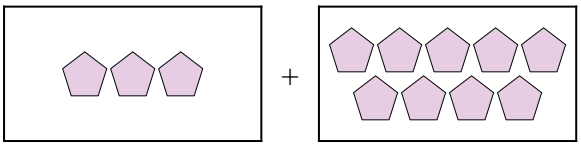

8) 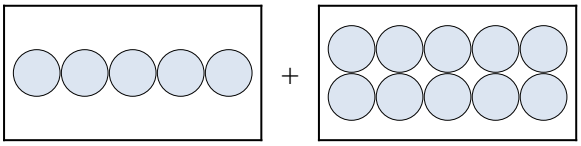

9) 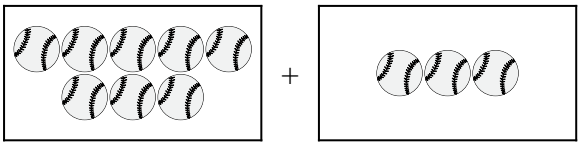

10) 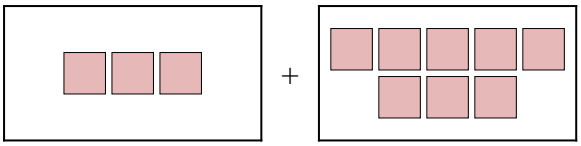

Answers

1. _____
2. _____
3. _____
4. _____
5. _____
6. _____
7. _____
8. _____
9. _____
10. _____

1-10	90	80	70	60	50	40	30	20	10	0

Matching Addition

Name: **Answer Key**

Express the visual problem as an equation with answer.

1) 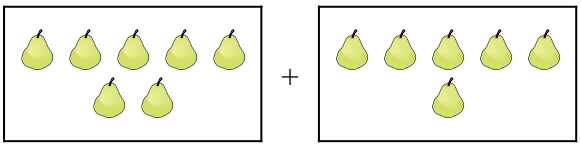

2) 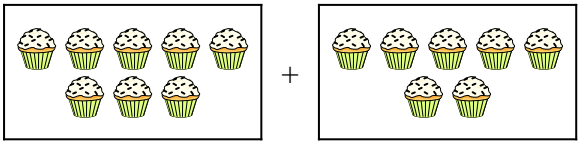

3) 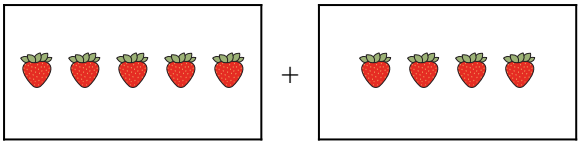

4) 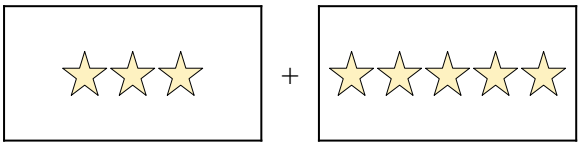

5) 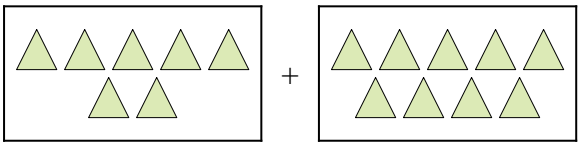

6) 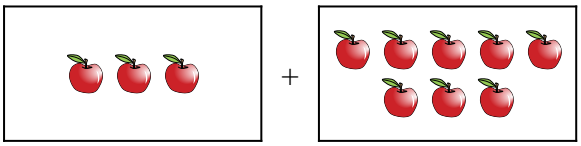

7) 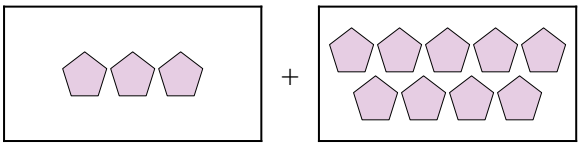

8) 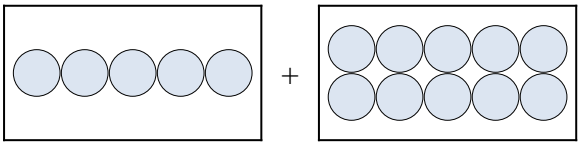

9) 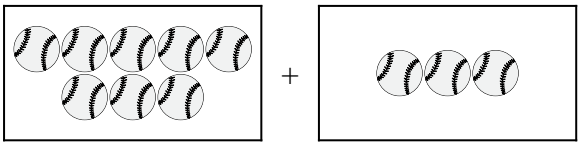

10) 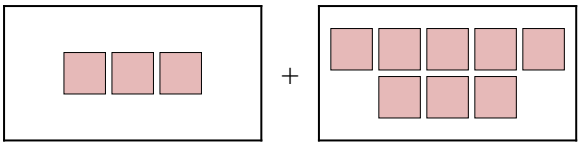

Answers

1. 7 + 6 = 13
2. 8 + 7 = 15
3. 5 + 4 = 9
4. 3 + 5 = 8
5. 7 + 9 = 16
6. 3 + 8 = 11
7. 3 + 9 = 12
8. 5 + 10 = 15
9. 8 + 3 = 11
10. 3 + 8 = 11

1-10	90	80	70	60	50	40	30	20	10	0