# Finding Angle between Two Points

Name:

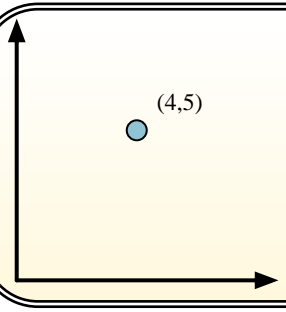

**Calculate the angle of the circle relative to (0,0).**

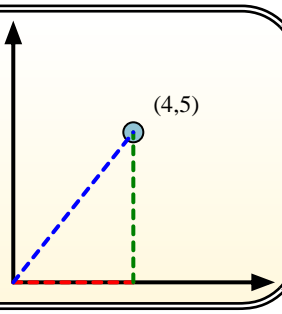

First find the slope.

$(y_2-y_1)\div(x_2-x_1) = m$

$(5-0)\div(4-0) = \mathbf{1.25}$

Then find the arc tangent (aka. inverse tangent) of the slope.

$\arctan(1.25) = \mathbf{51.34°}$

**1)**

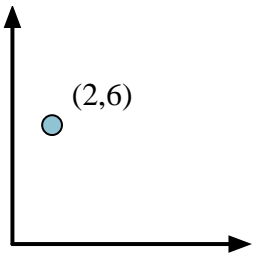


**2)**

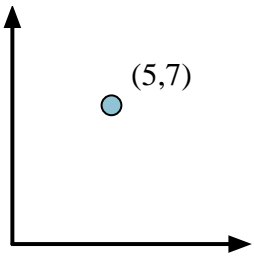


**3)**

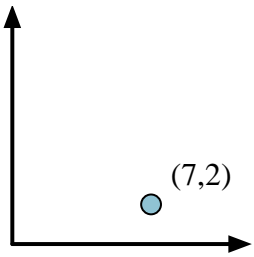


**4)**

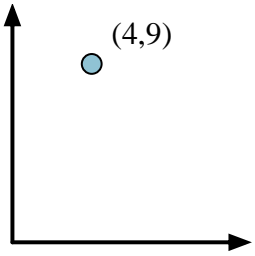


**5)**

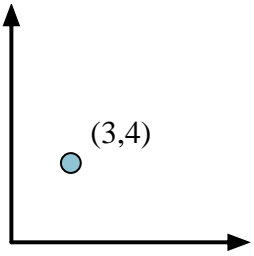


**6)**

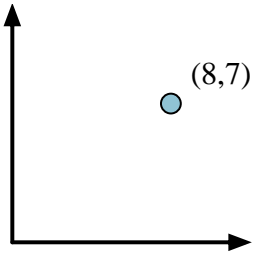


**7)**

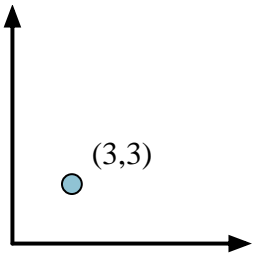


**8)**

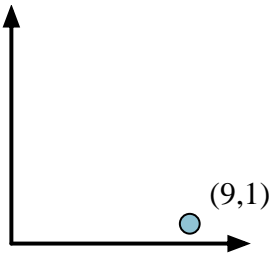


**9)**

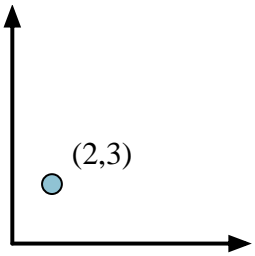


**10)**

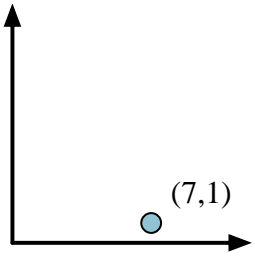


**11)**

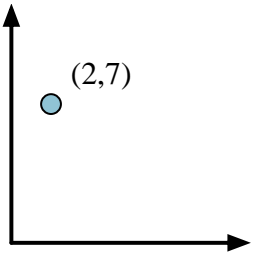


**12)**

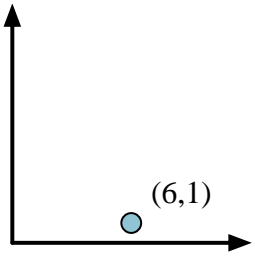


## Answers

1. _____
2. _____
3. _____
4. _____
5. _____
6. _____
7. _____
8. _____
9. _____
10. _____
11. _____
12. _____



| | | | | | | | | | | |
|---|---|---|---|---|---|---|---|---|---|---|
| 1-10 | 92 | 83 | 75 | 67 | 58 | 50 | 42 | 33 | 25 | 17 |
| 11-12 | 8 | 0 | | | | | | | | |

Finding Angle between Two Points

Name: **Answer Key**

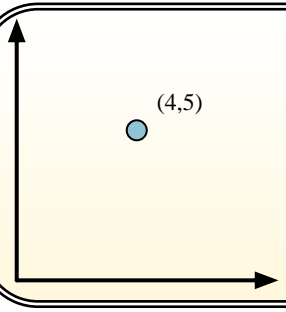

**Calculate the angle of the circle relative to (0,0).**

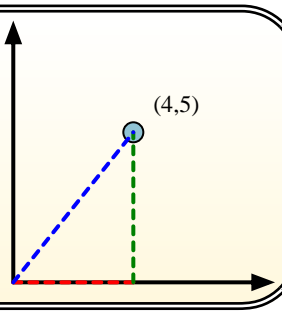

First find the slope.

$(y_2-y_1)\div(x_2-x_1) = m$

$(5-0)\div(4-0) =$ **1.25**

Then find the arc tangent (aka. inverse tangent) of the slope.

$\arctan(1.25) =$ **51.34°**

**1)**

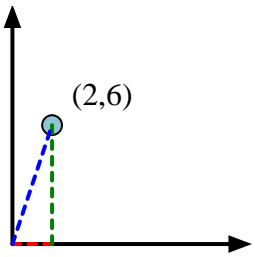


**2)**

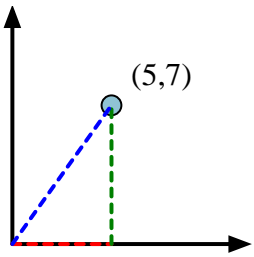


**3)**

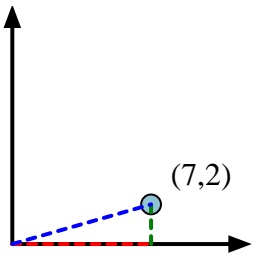


**4)**

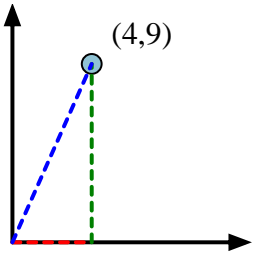


**5)**

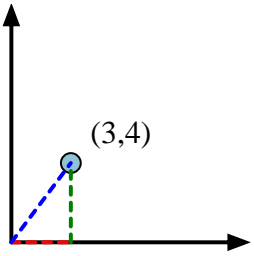


**6)**

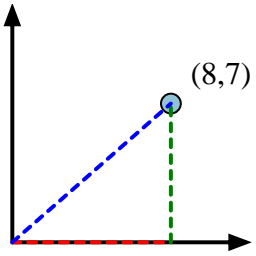


**7)**

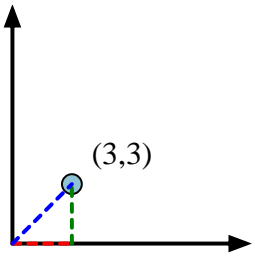


**8)**

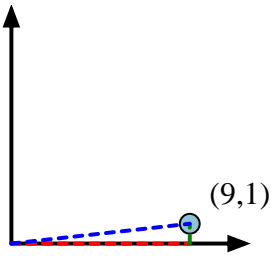


**9)**

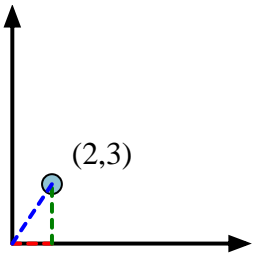


**10)**

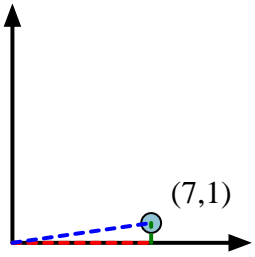


**11)**

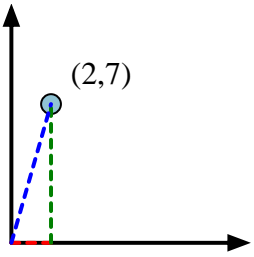


**12)**

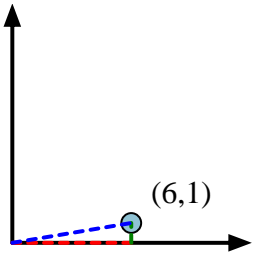


**Answers**

1. **71.57**
2. **54.46**
3. **15.95**
4. **66.04**
5. **53.13**
6. **41.19**
7. **45.00**
8. **6.34**
9. **56.31**
10. **8.13**
11. **74.05**
12. **9.46**



| | | | | | | | | | | |
|---|---|---|---|---|---|---|---|---|---|---|
| 1-10 | 92 | 83 | 75 | 67 | 58 | 50 | 42 | 33 | 25 | 17 |
| 11-12 | 8 | 0 | | | | | | | | |